Helmsman's Written Test

Name: _____

Date:_____

Navigational Aides

Please name the following navigational aides.

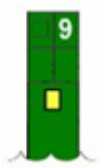

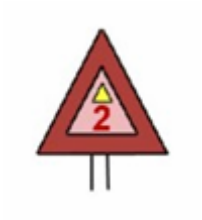

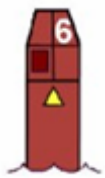

1. _____

3._____
(Hint: The tall towers marking the channel.)

2._____

Man Overboard

True or False (Circle one.)

1. To pick up someone who has fallen overboard, you should sail downwind directly at them. **True** **False**
2. Your sails should be luffing or in safety position when attempting to pull someone into the boat. **True** **False**
3. In the event that a crew member falls overboard, you should assign a spotter to keep an eye on the man overboard. **True** **False**

Docking

True or False (Circle one.)

1. Your sails should be pulled all the way in and powered up when preparing to dock. **True** **False**
2. You should always attempt to dock with the boat pointed into the wind (sails luffing). **True** **False**

Parts of the Boat

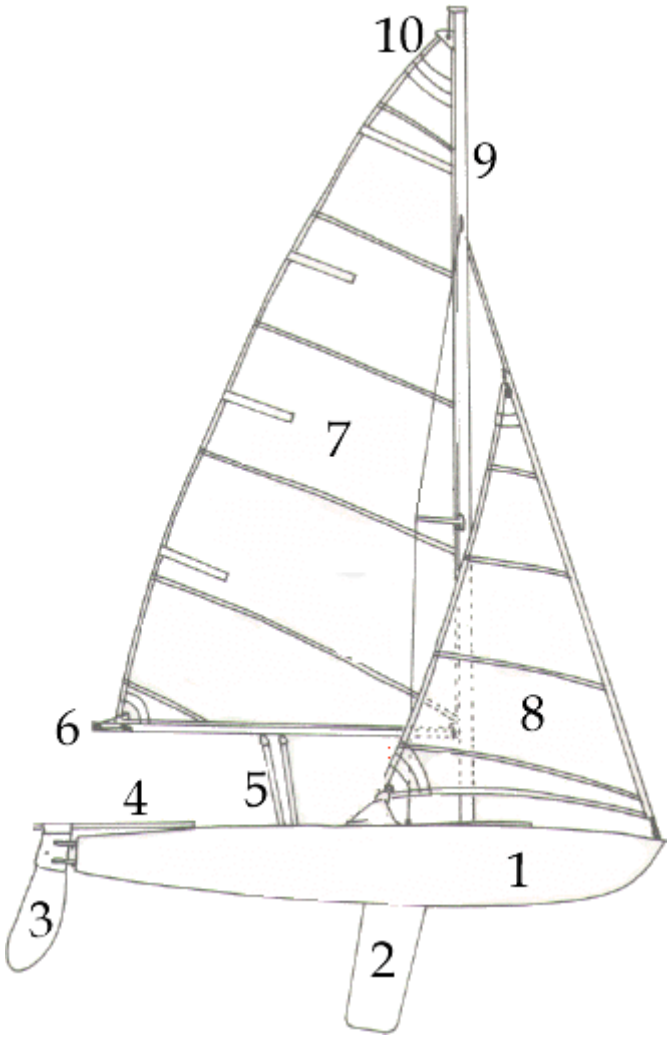

1._____

2._____

3._____

4._____

5._____
(Hint: It controls the main sail.)

6._____

7._____

8._____

9._____

10._____
(Hint: It pulls up the main sail.)

Wind Direction

Name 3 different ways to tell where the wind is coming from.

1. _____
2. _____
3. _____

Heading Up – Bearing Off

Please circle the correct choice.

Heading Up

- Heading up is pushing the tiller away from you.
- Heading up is pushing the tiller towards the sail.

Bearing Off

- Bearing off is pulling the tiller towards you.
- Bearing off is pulling the tiller away from the sail.

Parts of the Sail

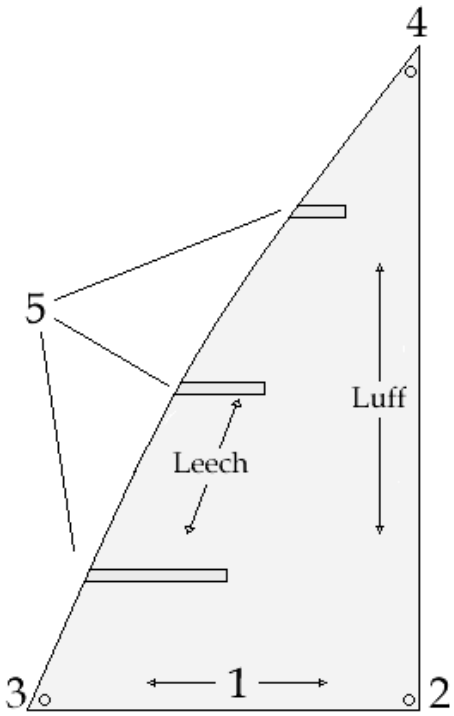

1. _____
2. _____
3. _____
4. _____
5. _____

Capsize Procedures

Please list the 4 steps that should be taken in the event that your boat capsizes.

1. _____
2. _____
3. _____
4. _____

Tacking – Jibing

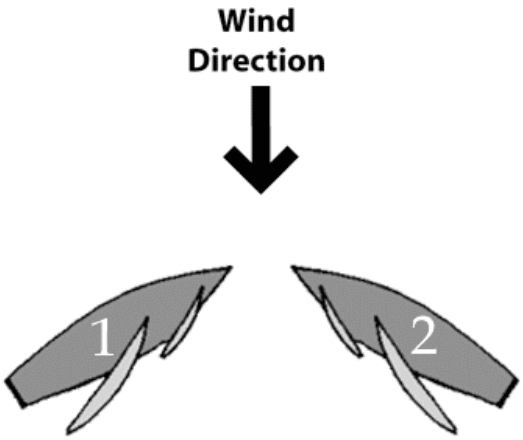

Please circle the correct choice.

<u>*Tacking*</u>

- "Tacking is pushing the tiller all the way towards the sail."
- "Tacking is pushing the tiller all the way away from you."

<u>*Jibing*</u>

- "Jibing is pulling the tiller all the way towards you."
- "Jibing is pulling the tiller all the way away from the sail."

Right of Way

<u>Part 1</u>: *Which boat has "right of way" over the other? Circle the boat you think has "right of way" and label which "right of way" rule it has.*

Right of way rule:

_____

<u>Part 2</u>: *Boat #2 is now a powerboat (not a lobster boat.) Who has right of way?*

Boat # _____